Classwork ☐ Date : ,,,,,,,,,,,,,,,,,,,,,,,,,,,,,,,,,,

Homework ☐ Practice : ☐

Advanced Kids' Series

UKG Math

Write the missing numbers.

1				
				10
11				
				20

Write backwards 20 to 1.

20				
15				
				6
				1

Classwork ☐ Date : ,,,,,,,,,,,,,,,,,,,,,,,,,,,,,,,,,,,,

Homework ☐ Practice : ☐

UKG Math

Advanced Kids' Series

What number comes after ?

21 .... 23 ....

25 .... 27 ....

29 .... 27 ....

33 .... 39 ....

37 .... 39 ....

What number comes before ?

.... 28 22 .... 36 30

....

26 .... 24 .... 34 32

Classwork ☐ Date : ,,,,,,,,,,,,,,,,,,,,,,,,,,,,,,,,,,,,,,

Homework ☐ Practice : ☐

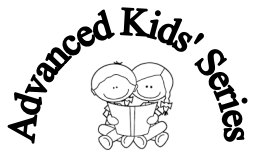

UKG Math

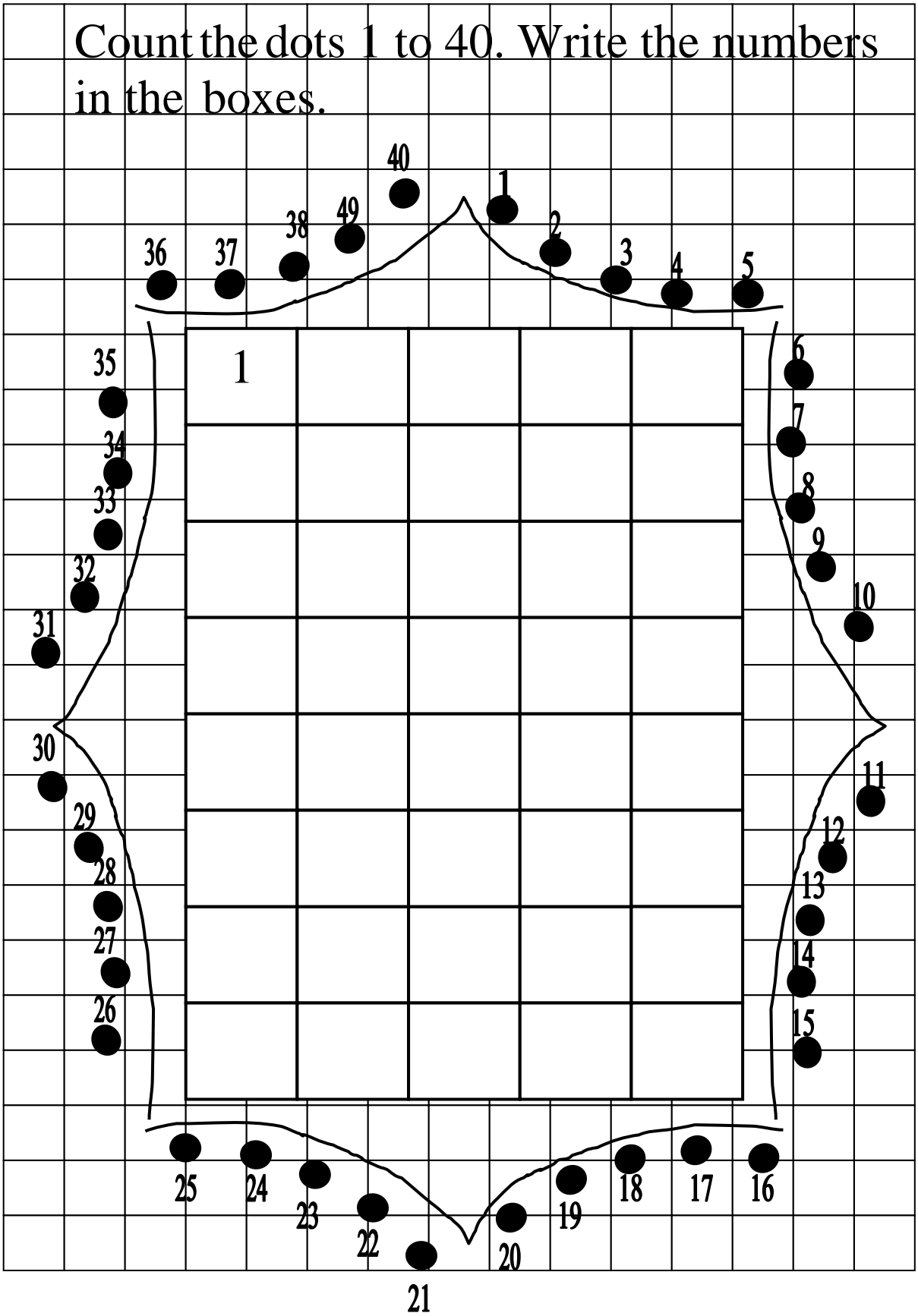

Count the dots 1 to 40. Write the numbers in the boxes.

Classwork ☐ Date : ,,,,,,,,,,,,,,,,,,,,,,,,,,,,,,,,,,,,,,

Homework ☐ Practice : ☐

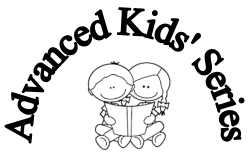

UKG Math

Write upwards. Bottom to top.

41	46	51	56	61

Fill in the missing numbers.

4			44	
		48		
	52			
56				

Classwork ☐ Date : ,,,,,,,,,,,,,,,,,,,,,,,,,,,,,,,,,,,,

Homework ☐ Practice : ☐

Advanced Kids' Series

UKG Math

Write the numbers 61 to 80.

61				

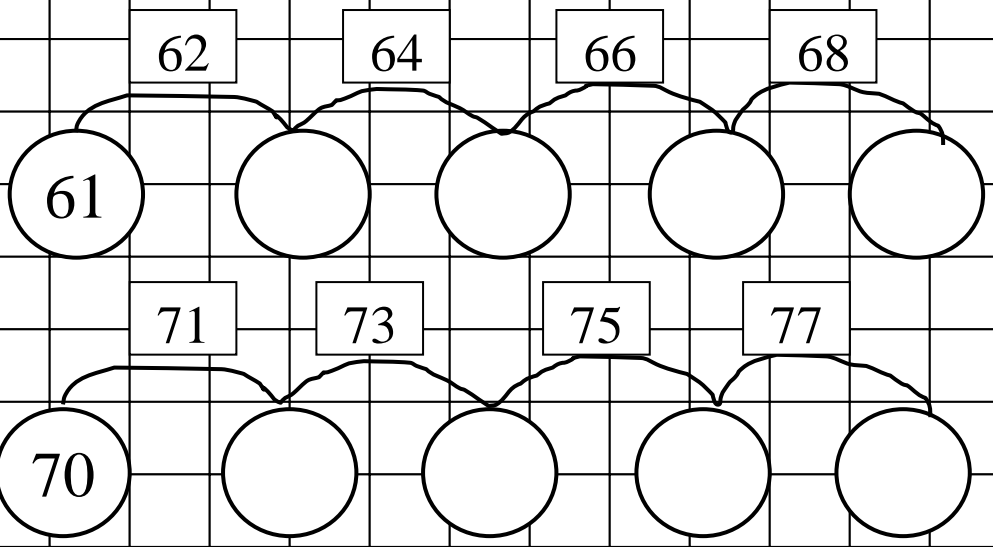

Jump by 2 and complete the numbers.

Classwork ☐ Date : ,,,,,,,,,,,,,,,,,,,,,,,,,,,,,,,,,,,,

Homework ☐ Practice : ☐

Advanced Kids' Series

UKG Math

Circle the correct numbers that come in order.

1	7	2	3	1 2 3
4	5	6	9	
7	8	4	9	
10	11	12	10	
13	14	11	15	
16	14	17	18	
19	20	21	17	
22	23	21	14	
28	29	30	35	

Classwork ☐ Date : ,,,,,,,,,,,,,,,,,,,,,,,,,,,,,,,,,,,,

Homework ☐ Practice : ☐

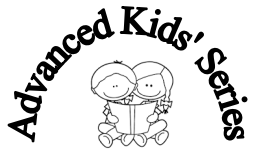

UKG Math

Match the same numbers.

20	24	25
22	21	27
21	22	20
27	20	21
24	25	23
23	27	22
26	28	24
25	26	28
28	30	26
29	29	30
30	23	29

Classwork ☐ Date : ,,,,,,,,,,,,,,,,,,,,,,,,,,,,,,,,,,,,

Homework ☐ Practice : ☐

Advanced Kids' Series

UKG Math

Complete numbers in the chain 31 to 50.

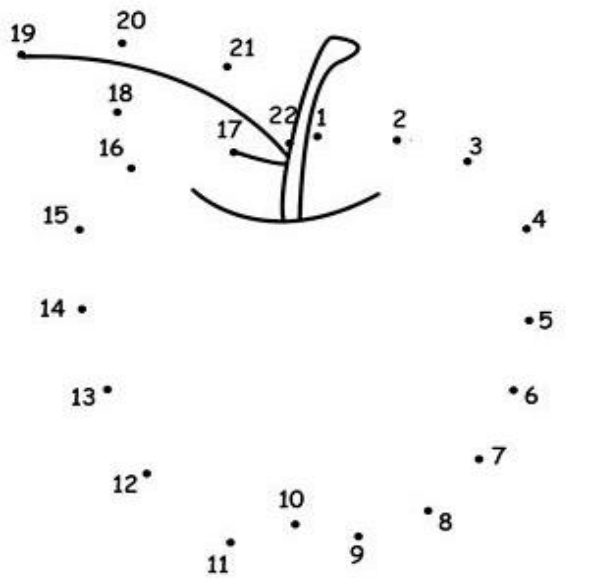

31

34

38

42

46

Classwork ☐ Date : ,,,,,,,,,,,,,,,,,,,,,,,,,,,,,,,,,,,,

Homework ☐ Practice : ☐

Advanced Kids' Series

UKG Math

Write the numbers followed by :

51 ☐

55 ☐

59 ☐

60 ☐

67 ☐

71 ☐

75 ☐

80 ☐

Classwork ☐ Date : ,,,,,,,,,,,,,,,,,,,,,,,,,,,,,,,,,,,,

Homework ☐ Practice : ☐

Advanced Kids' Series

UKG Math

Write the numbers backwards 80 to 1.

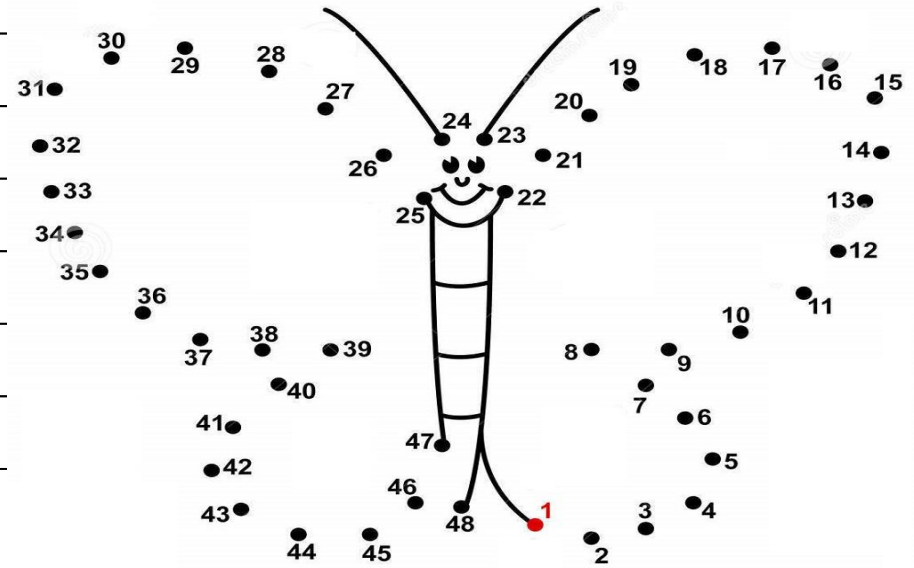

80									
									1